Landforms Labeling

Write the name of each landform.

Word Bank mountain valley plain island volcano canyon hill cave

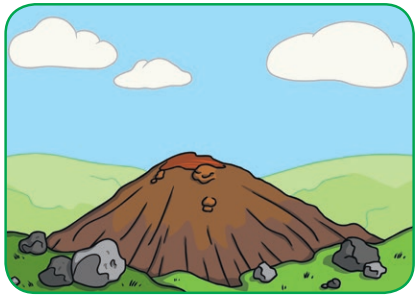

_____

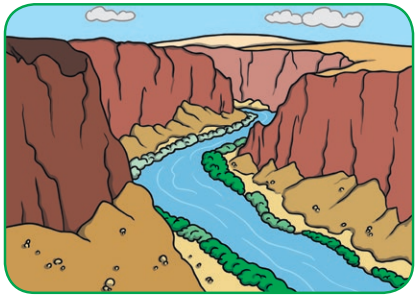

_____

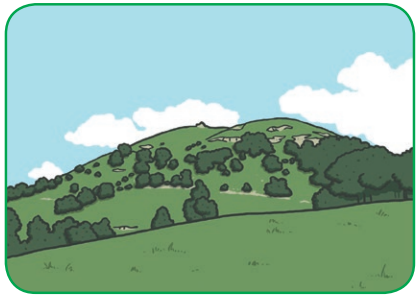

_____

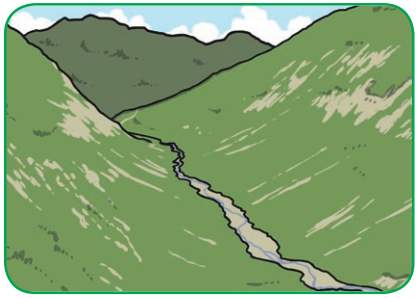

_____

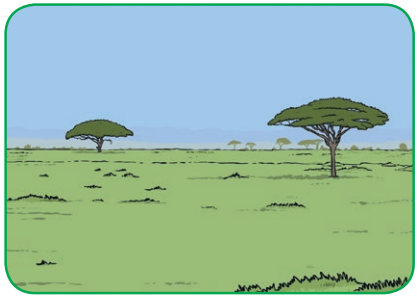

_____

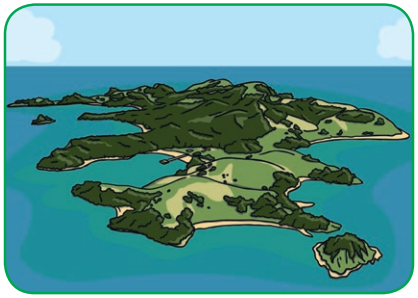

_____

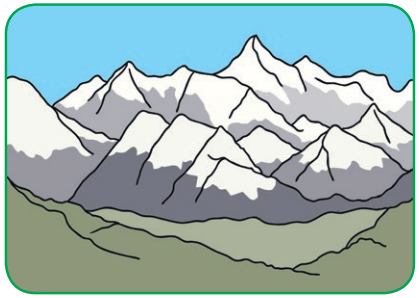

_____

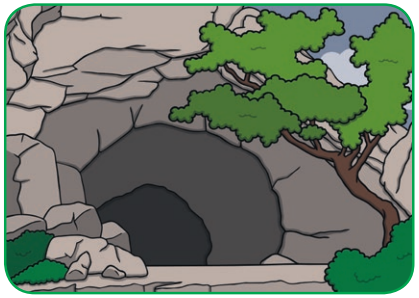

_____

Landforms Labeling **Answers**

Write the name of each landform.

Word Bank mountain valley plain island volcano canyon hill cave

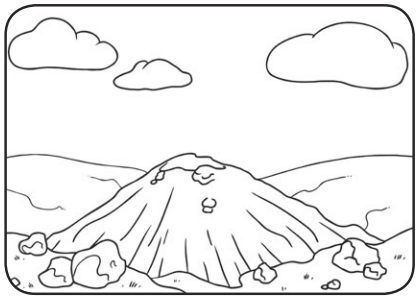

volcano

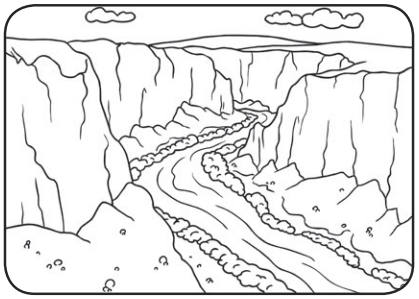

canyon

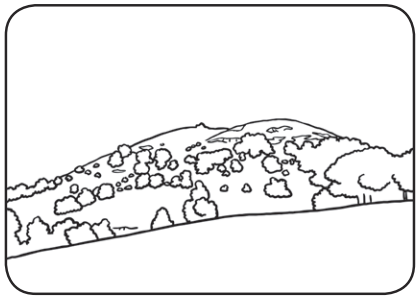

hill

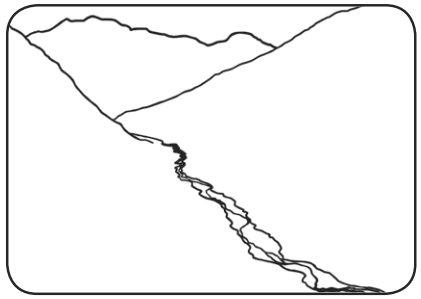

valley

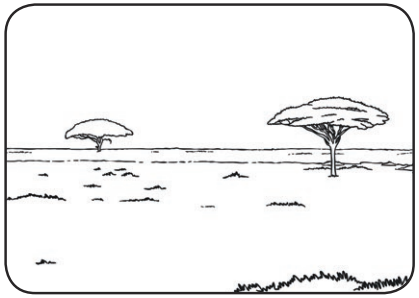

plain

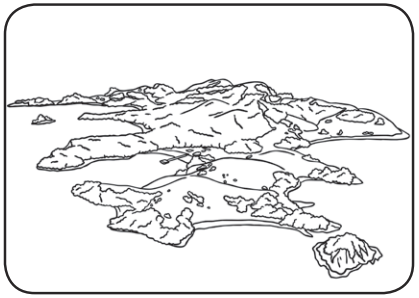

island

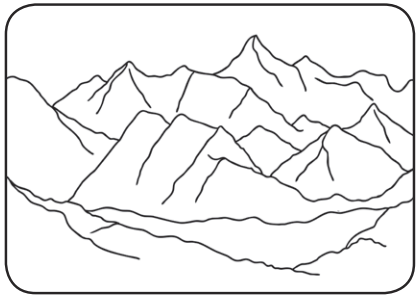

mountain

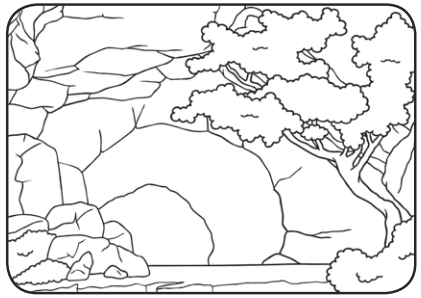

cave